Miss den Winkel und zeichne die Winkelsymmetrale!

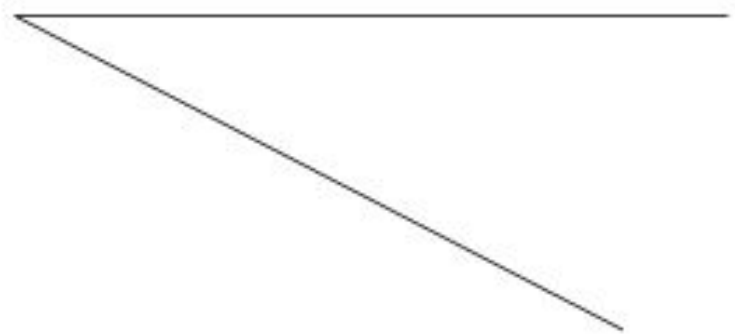

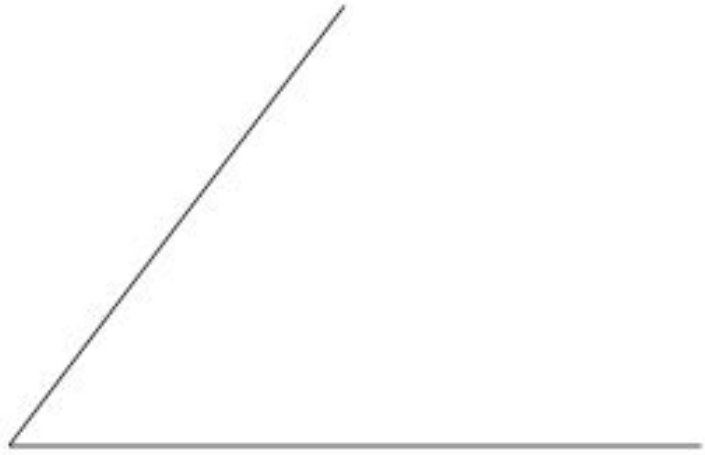

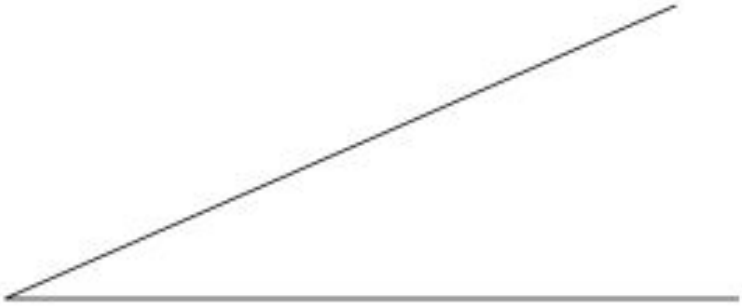

Angaben zu den Urhebern und Lizenzbedingungen der einzelnen Bestandteile dieses Dokuments finden Sie unter
https://www.tutory.de/entdecken/dokument/winkelsymmetrale-und-streckensymmetrale

Zeichne die Streckensymmetralen ein!

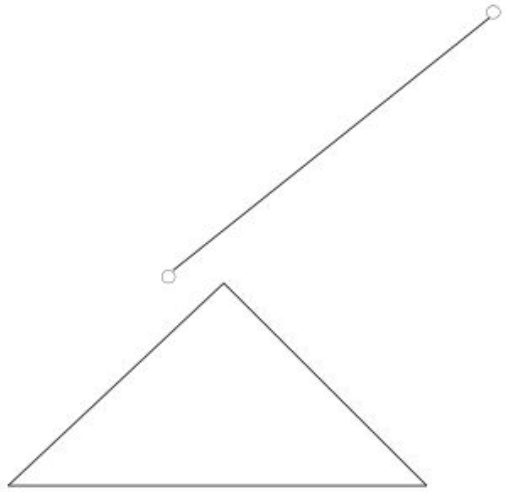

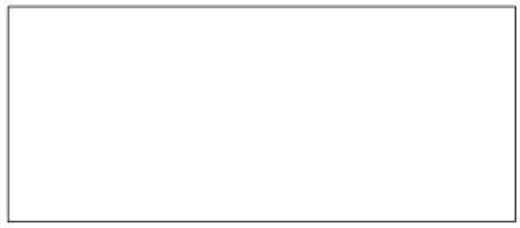

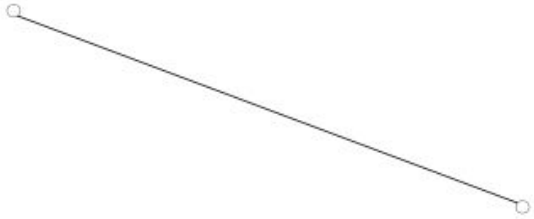

Angaben zu den Urhebern und Lizenzbedingungen der einzelnen Bestandteile dieses Dokuments finden Sie unter
https://www.tutory.de/entdecken/dokument/winkelsymmetrale-und-streckensymmetrale