Name: Tierische Zelle 22.09.2020

①

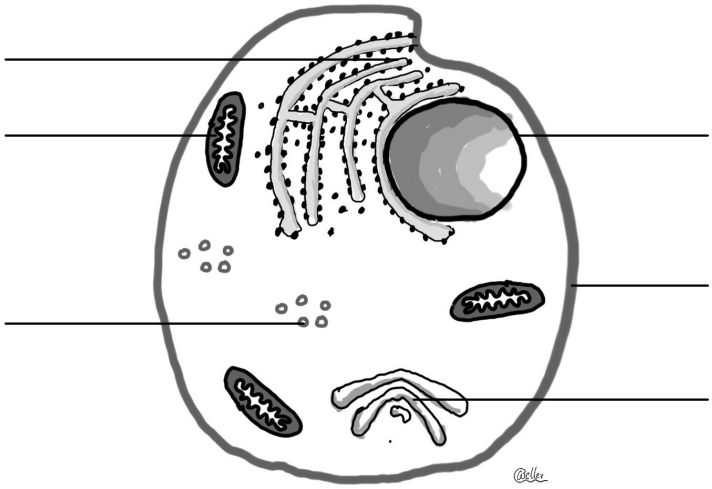

Beschrifte

M-Niveau

②

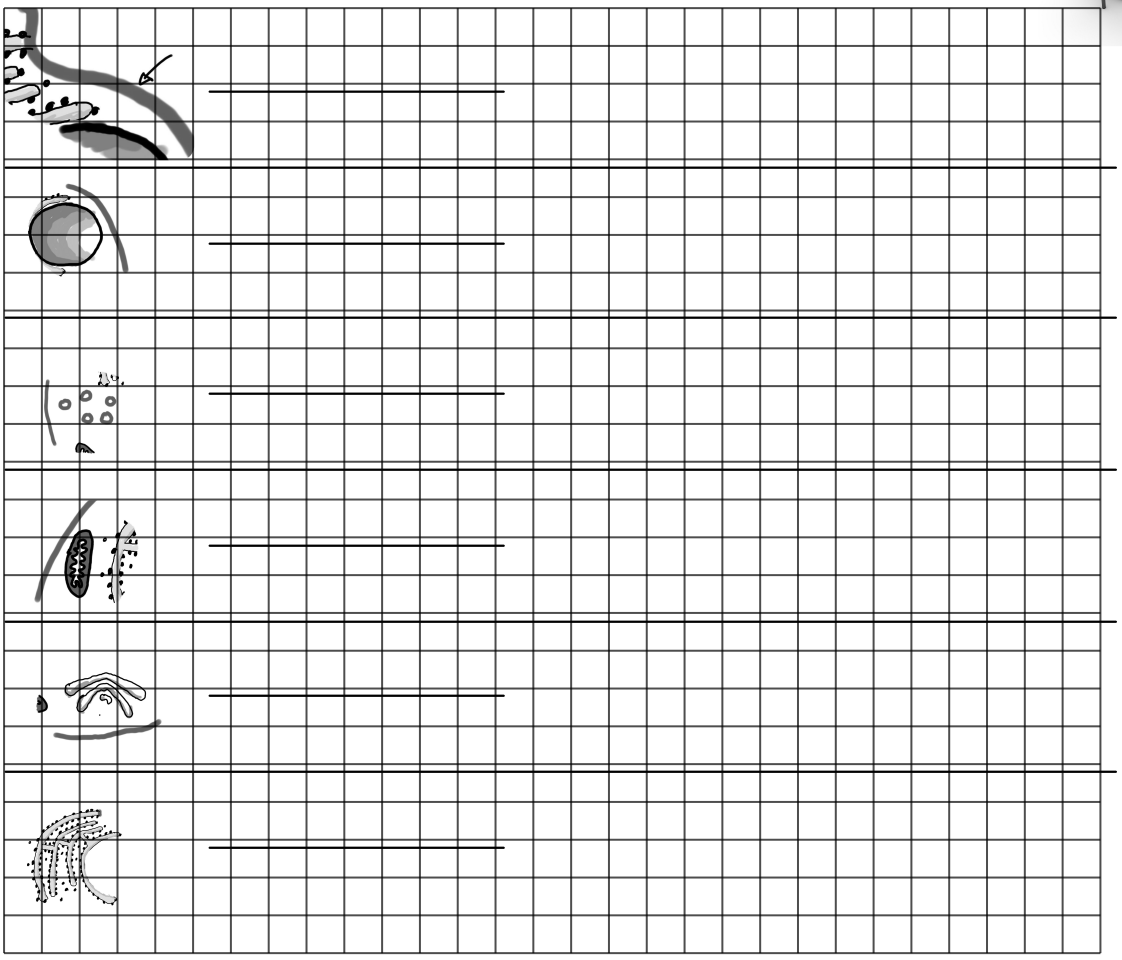

Finde die Hauptaufgaben der Organellen. Schreibe zuerst den Namen der Organelle und nimm dann das Buch S. 18/19 zu Hilfe. Schreibe die

Angaben zu den Urhebern und Lizenzbedingungen der einzelnen Bestandteile dieses Dokuments finden Sie unter
https://www.tutory.de/entdecken/dokument/tierische-zelle-2