Name: Tierische Zelle 21.09.2020

①

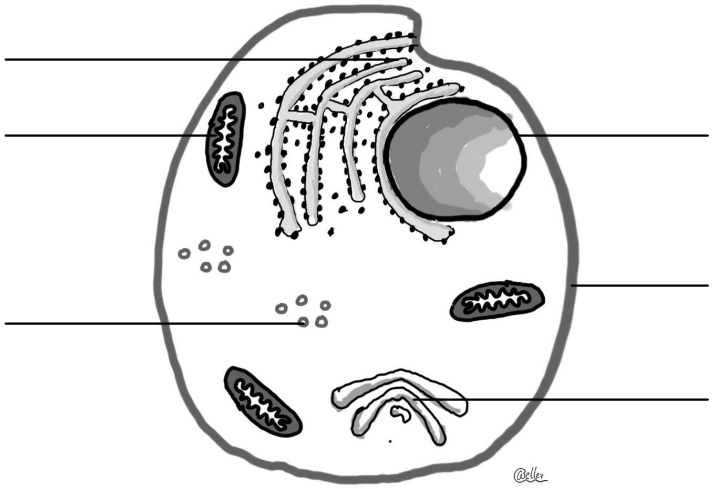

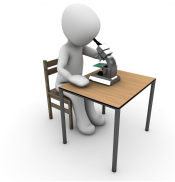

Beschrifte

L-Niveau

②

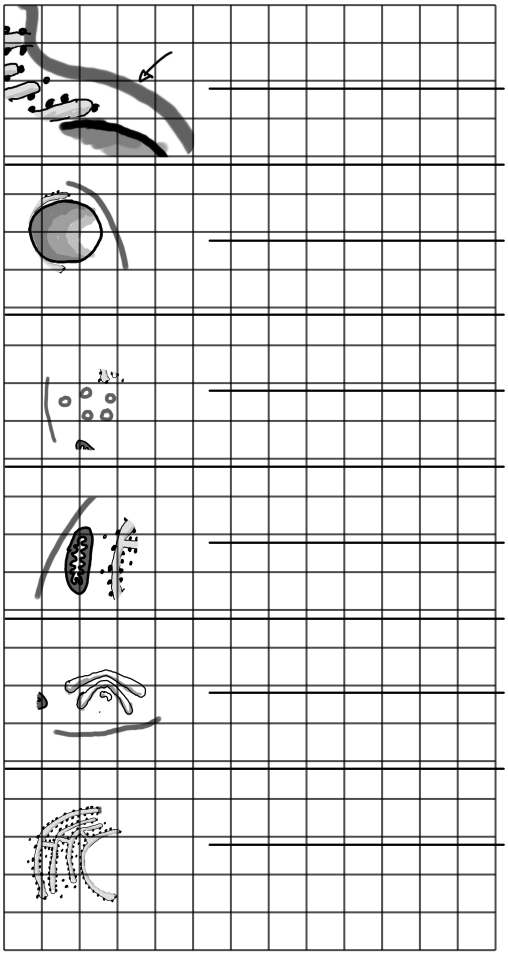

Schreibe noch einmal die Namen der Organelle und jeweils das Wortpaar aus der Learningapp:

Angaben zu den Urhebern und Lizenzbedingungen der einzelnen Bestandteile dieses Dokuments finden Sie unter
https://www.tutory.de/entdecken/dokument/tierische-zelle-1