Station

Das Koordinatensystem

Tragt die angegebenen Punkte in das Koordinatensystem ein.

A A(2|5), B(0|4), C(5|6), D(6|0), E(3|7), F(4|1), G(1|2), H(7|3)

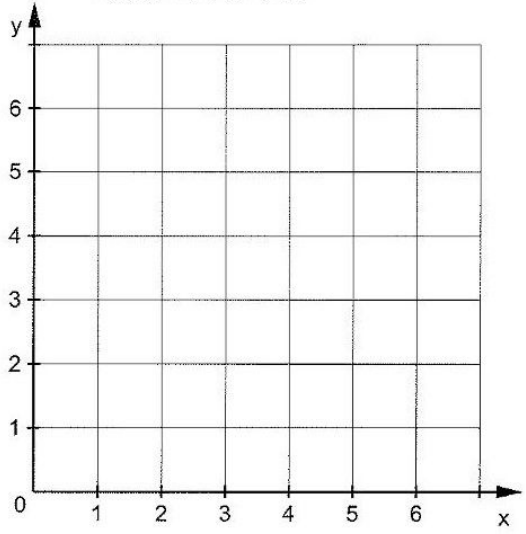

B A(5|2), B(4|0), C(6|5), D(0|6), E(7|3), F(1|4), G(2|1), H(3|7)

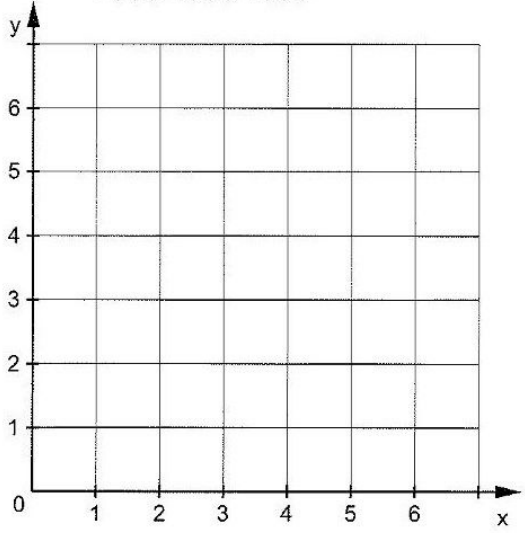

Station

Das Koordinatensystem

Bestimmt die fehlenden Koordinaten der Punkte.

A

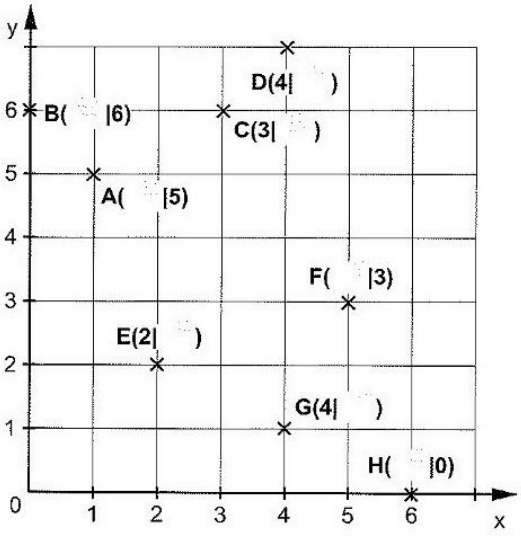

B

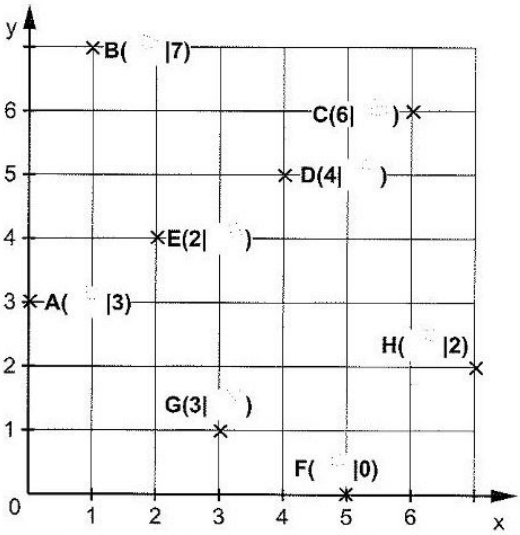

Angaben zu den Urhebern und Lizenzbedingungen der einzelnen Bestandteile dieses Dokuments finden Sie unter
https://www.tutory.de/entdecken/dokument/stationenlernen-mathematik-5-xi

Angaben zu den Urhebern und Lizenzbedingungen der einzelnen Bestandteile dieses Dokuments finden Sie unter
https://www.tutory.de/entdecken/dokument/stationenlernen-mathematik-5-xi