E

Station

Drehsymmetrische Figuren

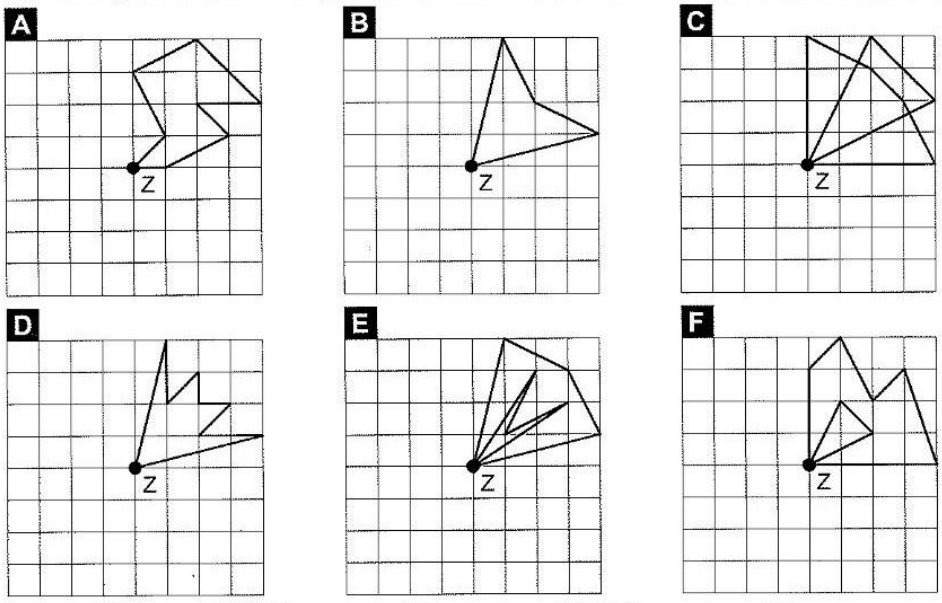

Drehe die Figuren um den Punkt Z jeweils um 90°, 180° und 270° weiter. Du kannst dein Bild farbig anlegen.

E

Station

Muster und Ordnungen

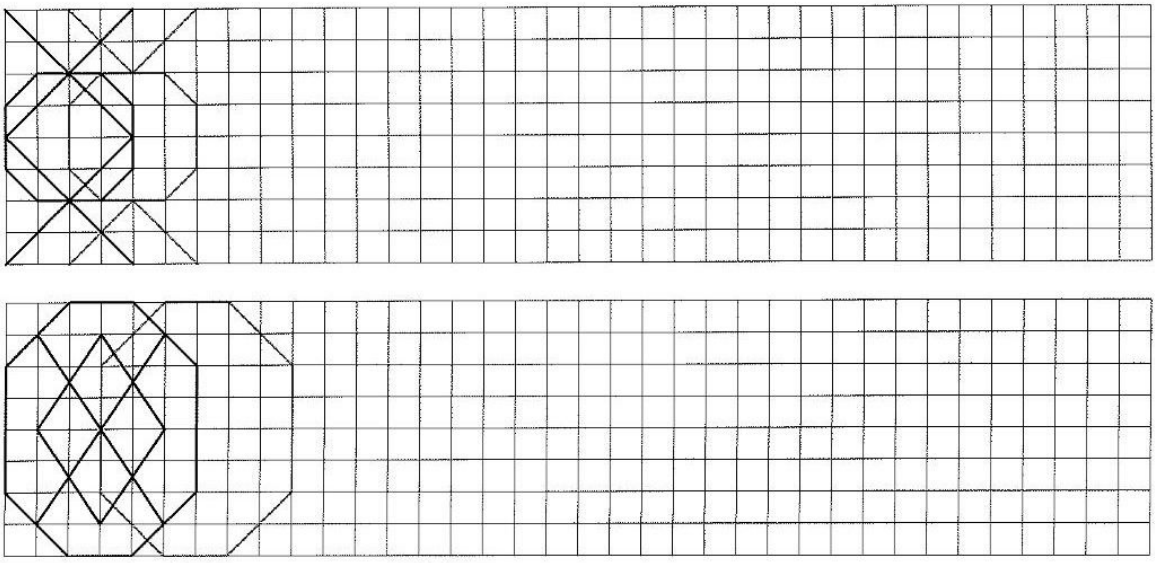

Zeichne die jeweiligen Muster weiter. Du kannst dein Bild farbig ausmalen.

Angaben zu den Urhebern und Lizenzbedingungen der einzelnen Bestandteile dieses Dokuments finden Sie unter
https://www.tutory.de/entdecken/dokument/stationenlernen-geometrie-3-4-xv

Station

E

Kreis und Kreismuster

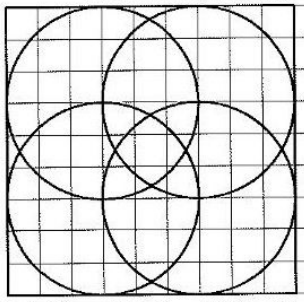

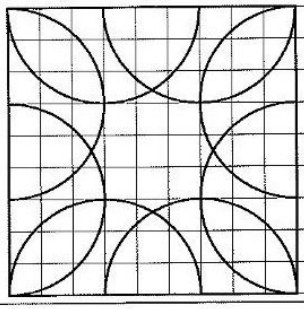

Zeichne die jeweiligen Muster weiter. Du kannst dein Bild farbig ausmalen.

Station

E

Ecken, Kanten und Flächen von Körpern

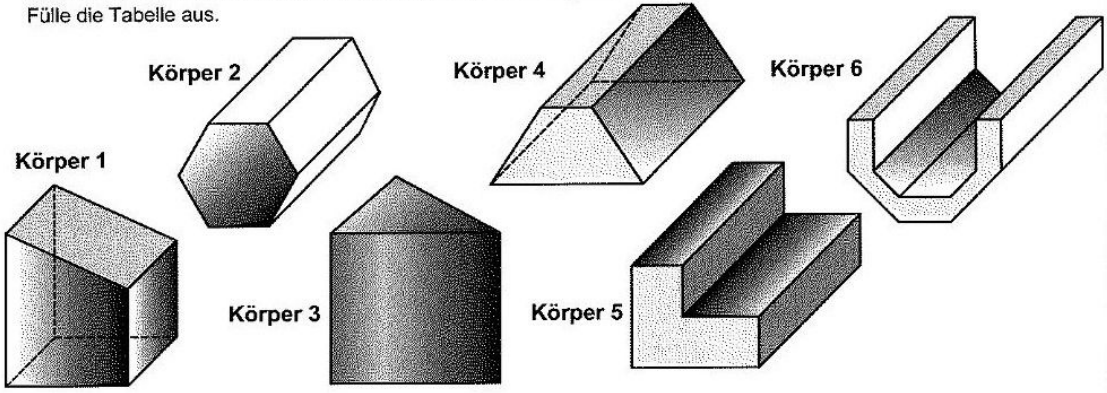

Fülle die Tabelle aus.

Anzahl	Körper 1	Körper 2	Körper 3	Körper 4	Körper 5	Körper 6
Ecken						
Kanten						
Flächen						

Angaben zu den Urhebern und Lizenzbedingungen der einzelnen Bestandteile dieses Dokuments finden Sie unter
https://www.tutory.de/entdecken/dokument/stationenlernen-geometrie-3-4-xv