① Löse die folgenden Gleichungen.

$7x + 16 = 30$

$25x - 29 = 21$

$6x + 4 = 3x + 25$

$9x + 5 = 4x + 20$

$9x + 9 = 5x - 65$

$4x + 12 = 2x - 16$

Angaben zu den Urhebern und Lizenzbedingungen der einzelnen Bestandteile dieses Dokuments finden Sie unter
https://www.tutory.de/entdecken/dokument/gleichungen-klasse-8

② Löse die folgenden Gleichungen.

$5x + 1 = 2x + 13$

$6x + 2 = 2x + 10$

$7x + 3 = 5x + 13$

$5x + 2 = 3x + 8$

$4x - 1 = x + 11$

$7x - 7 = 3x + 17$

Angaben zu den Urhebern und Lizenzbedingungen der einzelnen Bestandteile dieses Dokuments finden Sie unter
https://www.tutory.de/entdecken/dokument/gleichungen-klasse-8

③ Löse die folgenden Gleichungen.

$20x - 14 = 4x + 82$

$7x - 5 = 4x + 28$

$15x - 12 = 5x - 72$

$3x - 2 = x + 10$

$4x + 3 = x + 6$

$5x - 7 = x + 5$

Angaben zu den Urhebern und Lizenzbedingungen der einzelnen Bestandteile dieses Dokuments finden Sie unter
https://www.tutory.de/entdecken/dokument/gleichungen-klasse-8