Name: Arbeitsblatt 1: Bruchteile bestimmen 08.06.2019

①

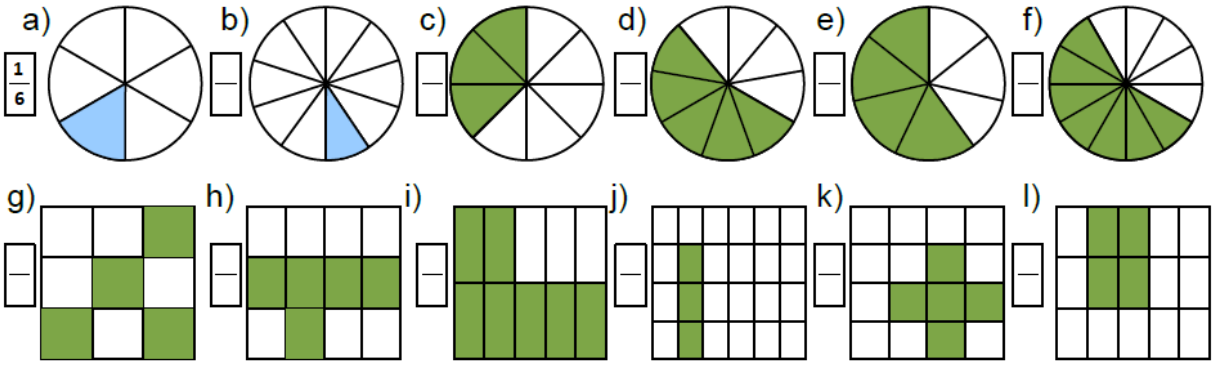

Welcher Bruchteil ist gefärbt? Schreibe das Ergebnis als Bruch wie im Beispiel a).

②

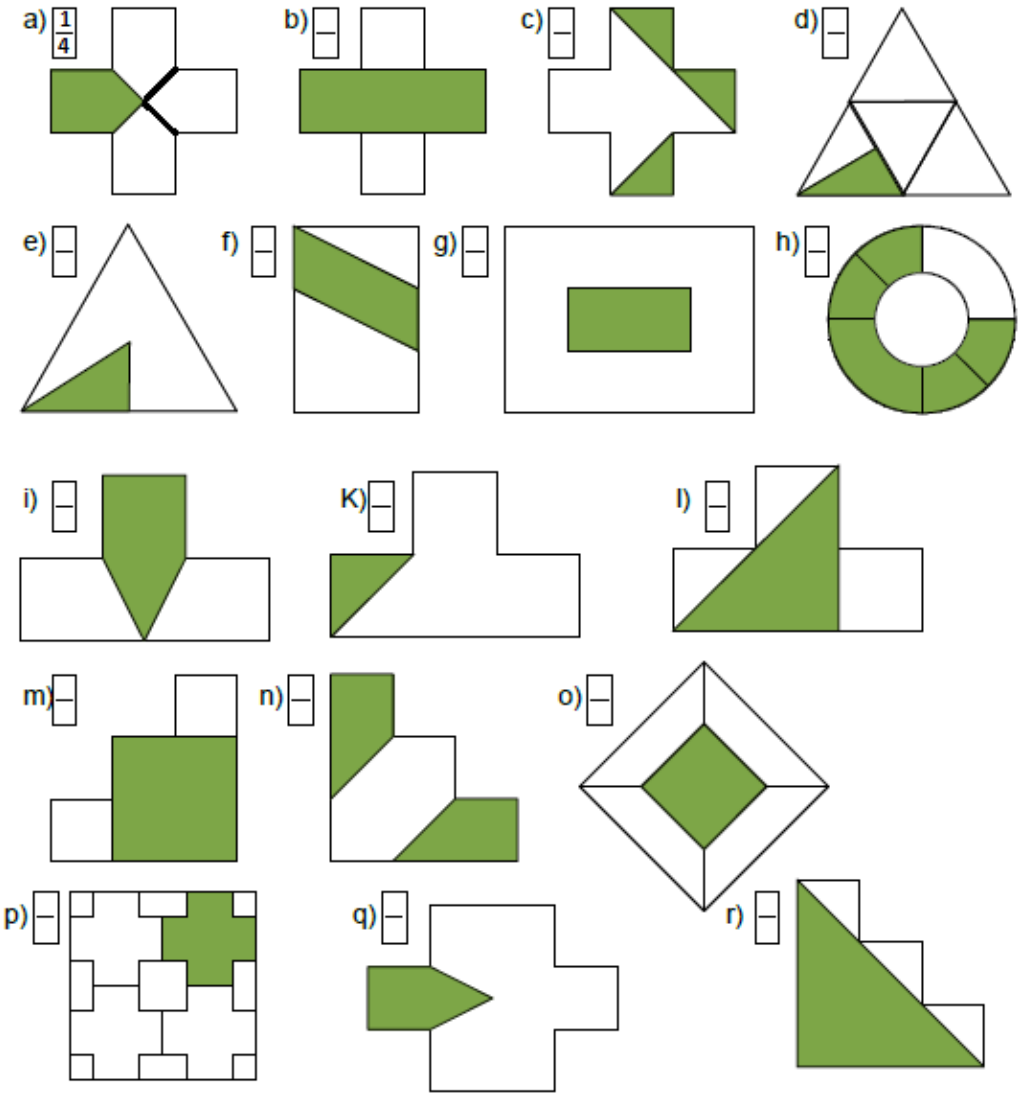

Unterteile die Figur in gleich große Bereiche und bestimme den Bruch, den der gefärbte Anteil darstellt.

Angaben zu den Urhebern und Lizenzbedingungen der einzelnen Bestandteile dieses Dokuments finden Sie unter
https://www.tutory.de/entdecken/dokument/arbeitsblatt-1-bruchteile-bestimmen